F2 Maths - Consolidation of Skills

1. Fill in the missing numbers

1		3			6				10

	7	8			11			14	

	12	13				17		19	

2. Work out the addition problems?

you can use objects such as lego to help you

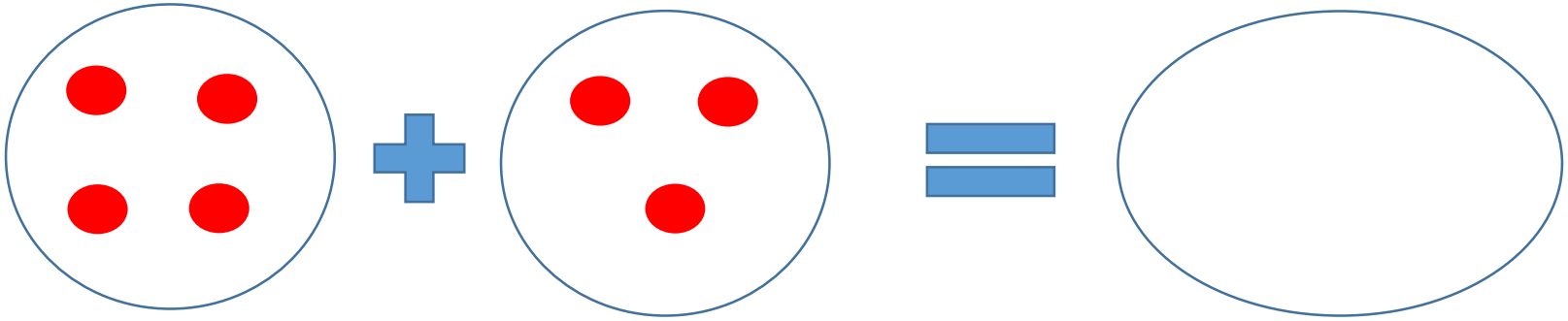

_____ + _____ = _____

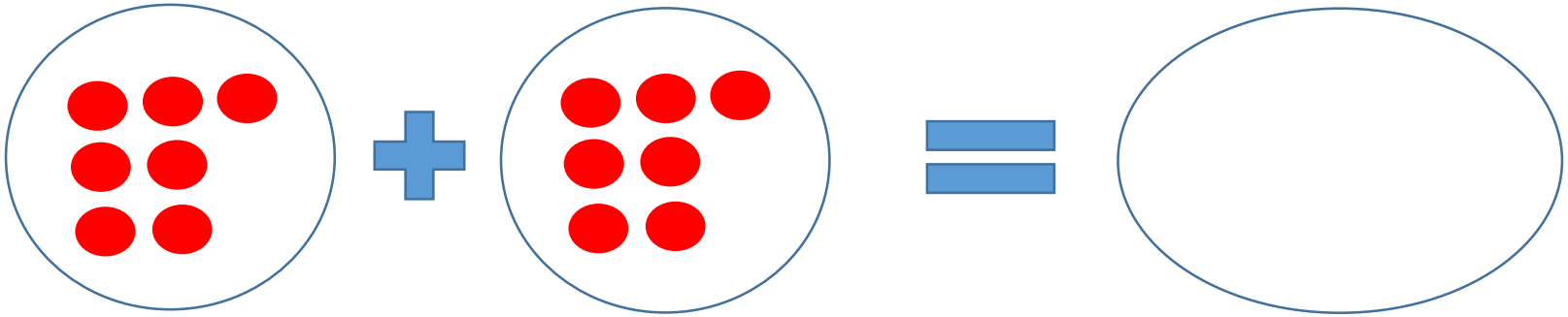

_____ + _____ = _____

3.

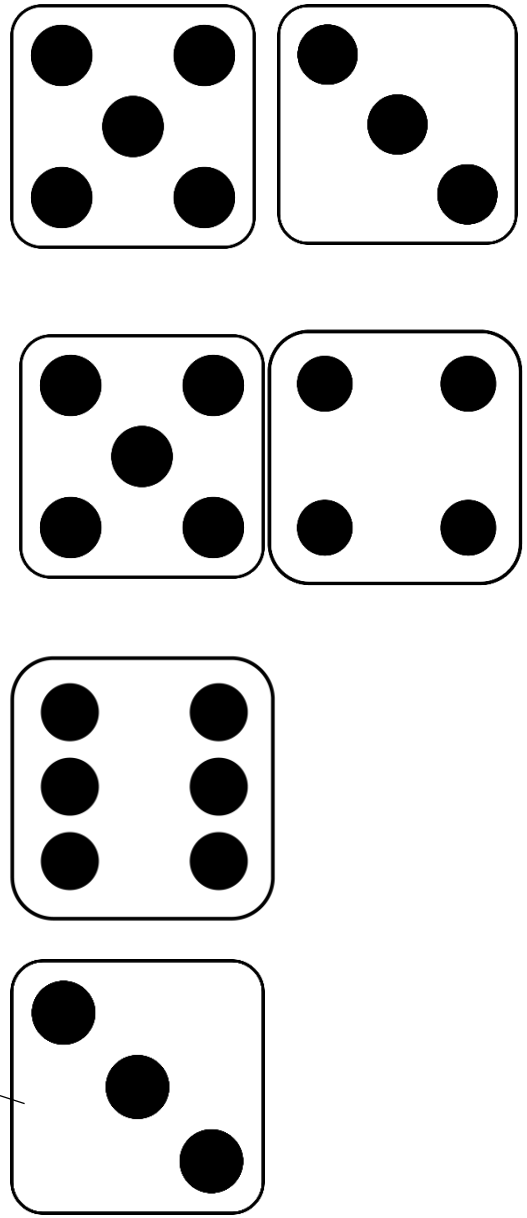

Match the number to the quantity

6

8

3

9

4.

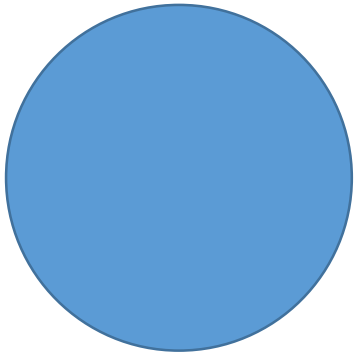

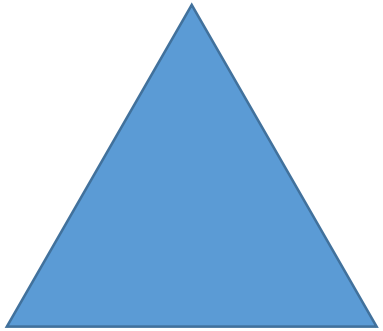

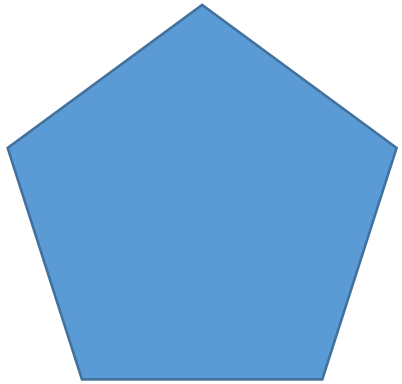

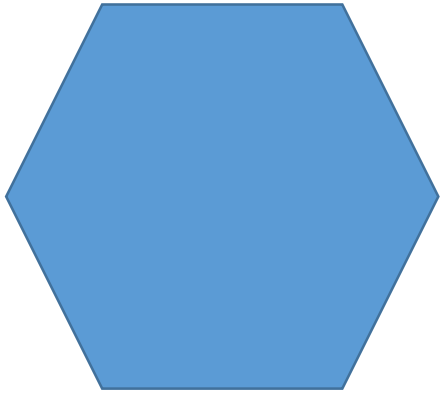

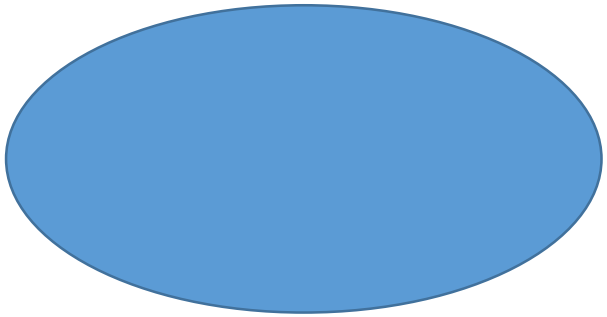

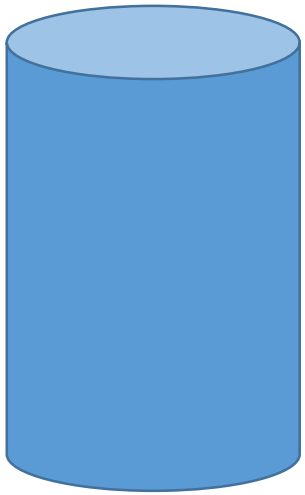

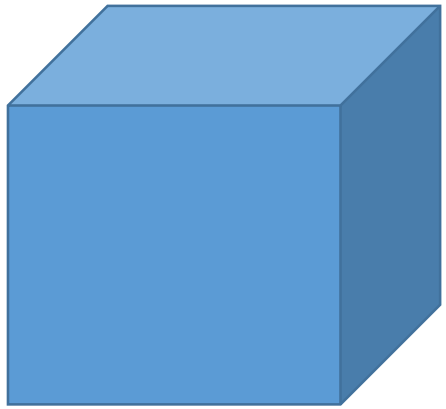

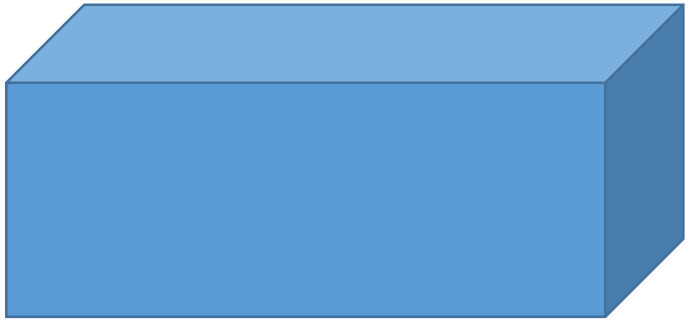

Name the shape